DOSKONALIMY UMIEJĘTNOŚĆ LICZENIA

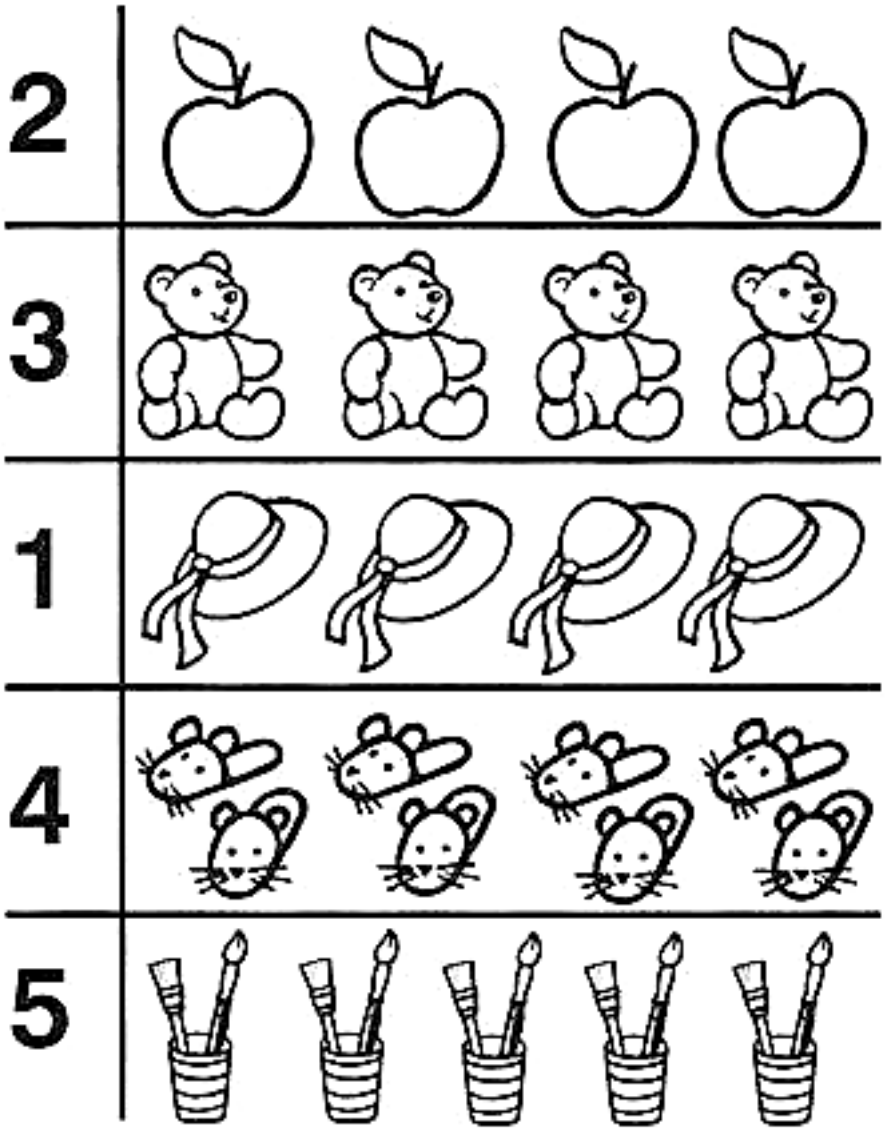

Zad. 1. Pokoloruj odpowiednią ilość przedmiotów.

2.

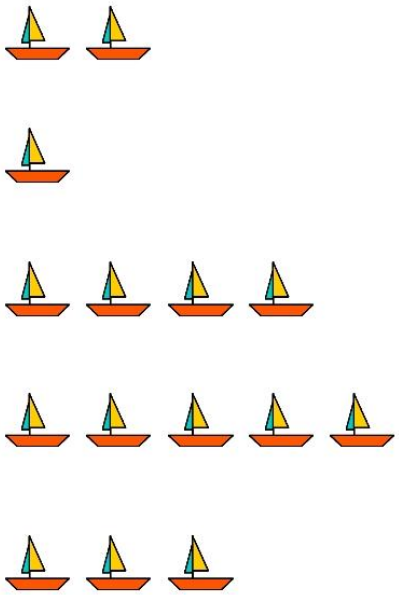

Połącz cyfrę z odpowiednią ilością przedmiotów.

1

2

3

4

5

© 2012 www.edusio.pl

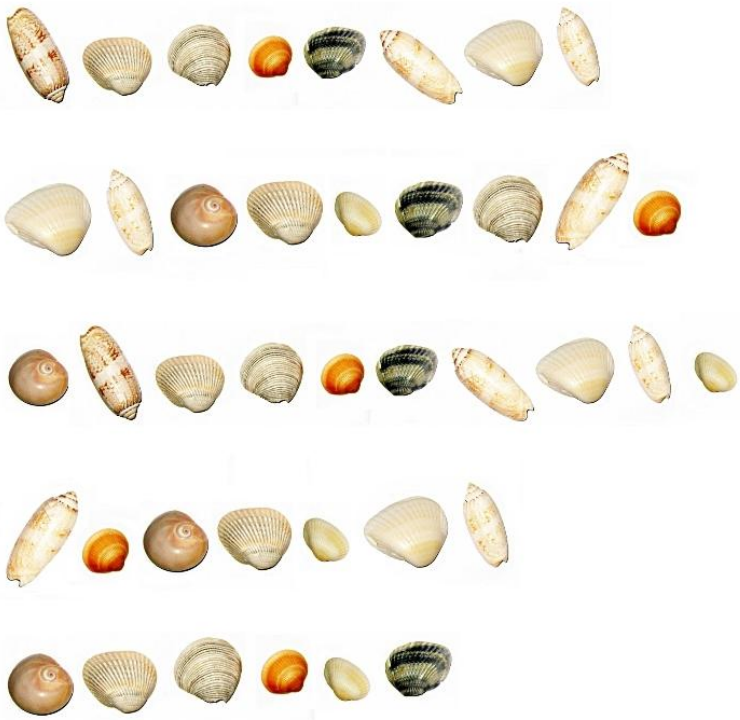

6

7

8

9

10

© 2012 www.edusio.pl

3.

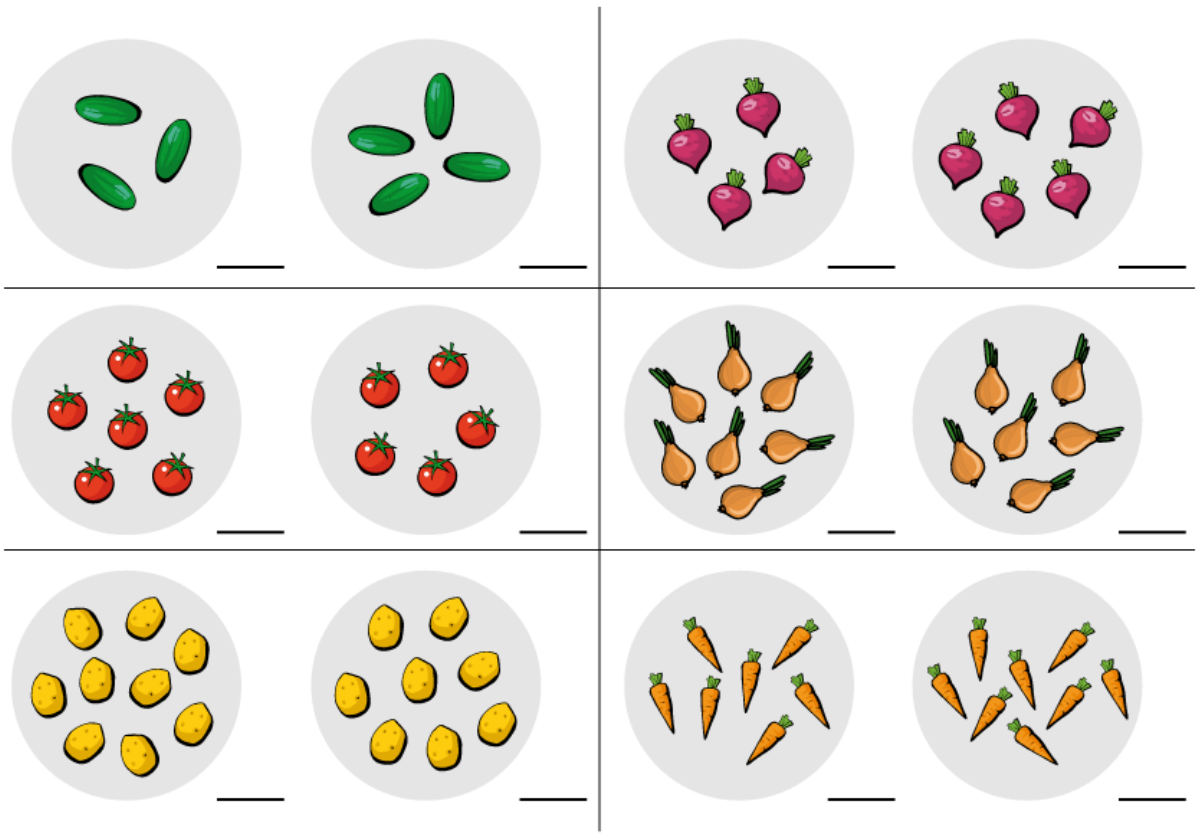

Policz ile warzyw jest w danym zbiorze i wpisz właściwą cyfrę. Otocz pętlą zbiór, który ma więcej elementów.

4. Policz i wpisz właściwą cyfrę.

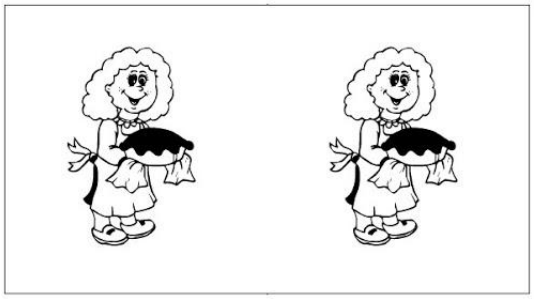

$1 + 1 = \_$

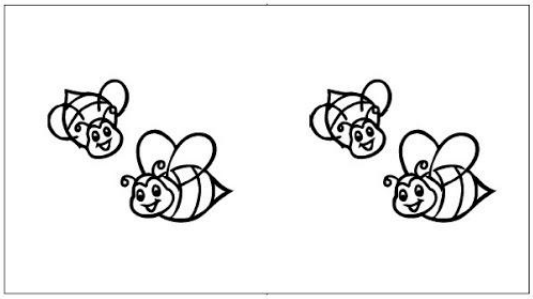

$2 + 2 = \_$

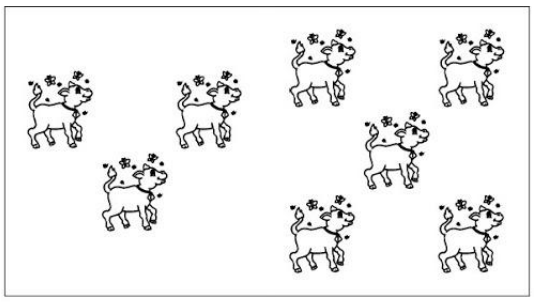

$3 + 5 = \_$

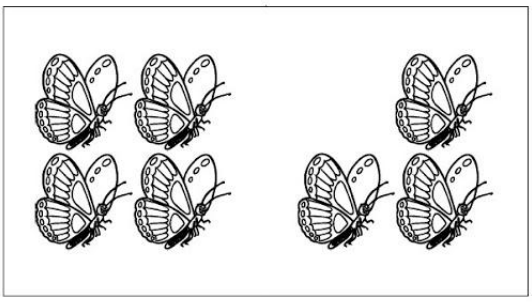

$4 + 3 = \_$

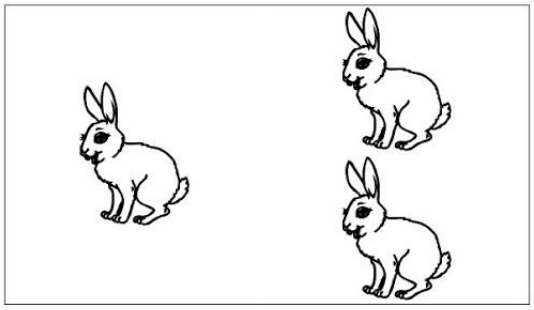

$1 + 2 = \_$

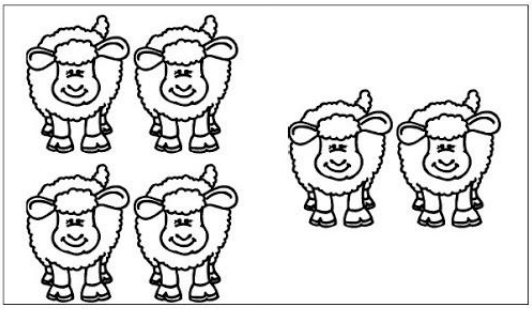

$4 + 2 = \_$

2 7 3 8 6 4

https://mala275.blogspot.com

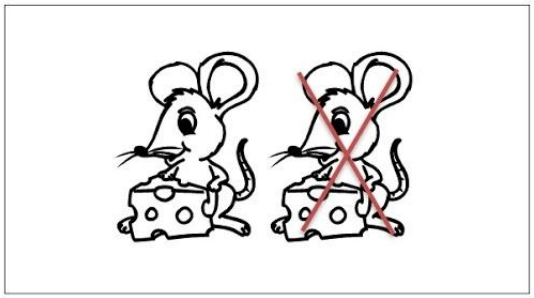

2 - 1 = _

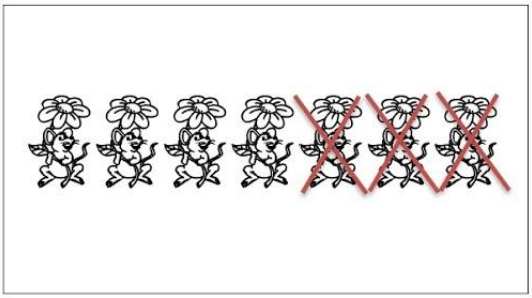

7 - 3 = _

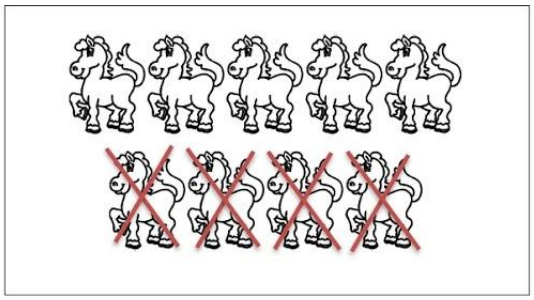

9 - 4 = _

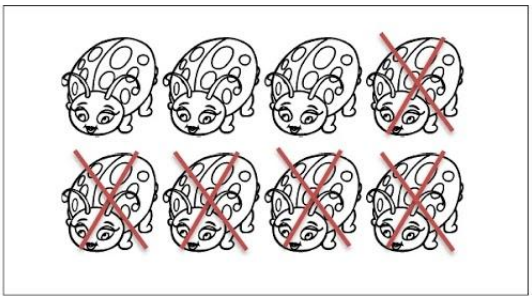

8 - 5 = _

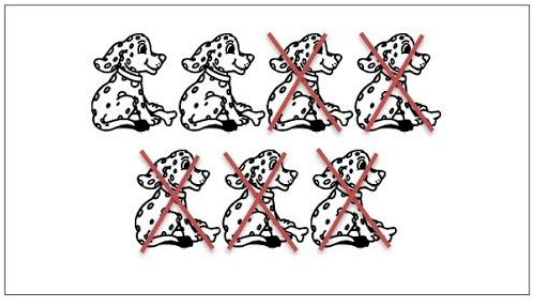

7 - 5 = _

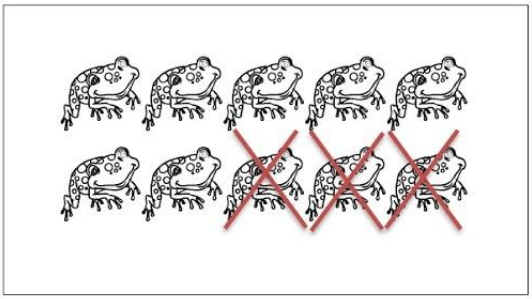

10 - 3 = _

5 1 7 3 2 4

https://mala275.blogspot.com

Opr. Magdalena Wieczorek